Outcome 2 – Reflecting Shapes in Lines of Symmetry

Bronze example

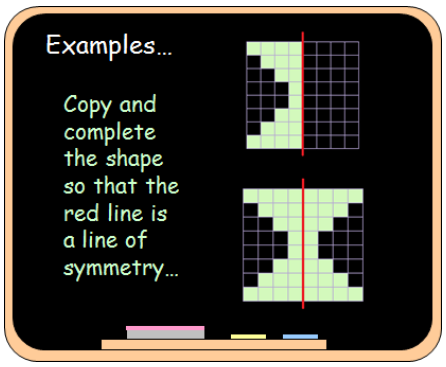

Silver example

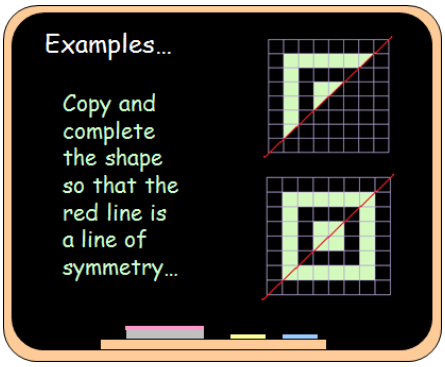

Gold example

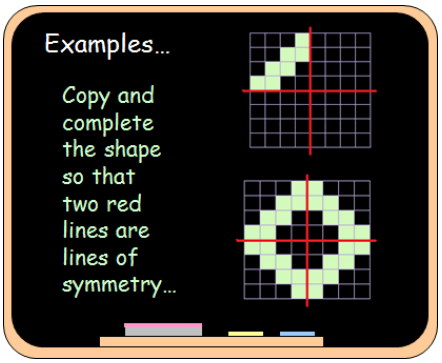

Bronze Questions

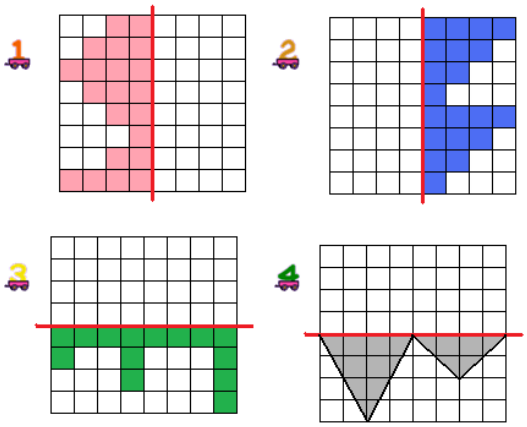

Complete the shape so that the red line is a line of symmetry...

Silver Questions

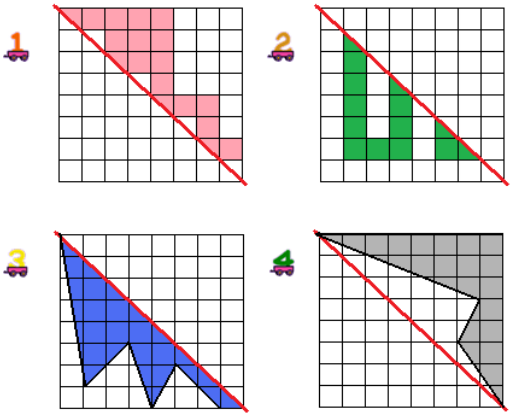

Complete the shape so that the red line is a line of symmetry...

Gold Questions

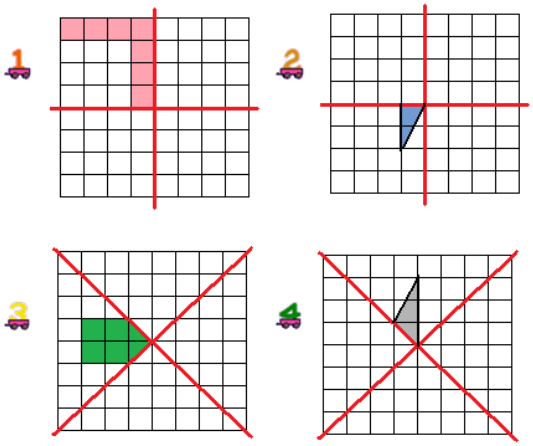

Complete the shape so that the red lines are lines of symmetry...

© Cdmasterworks Ltd 2012

Bronze Answers

1
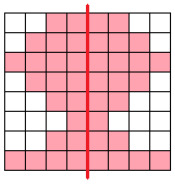

2
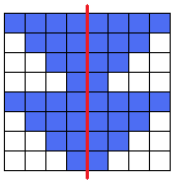

3
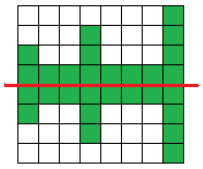

4
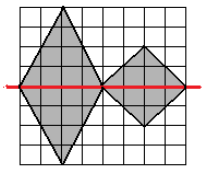

Silver Answers

1
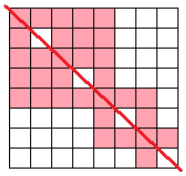

2
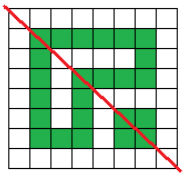

3
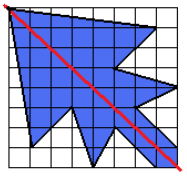

4
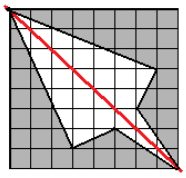

Gold Answers

1
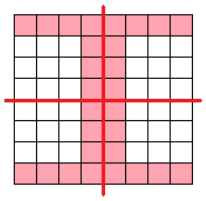

2
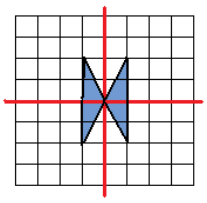

3
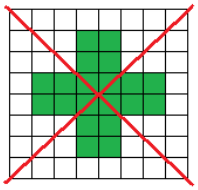

4
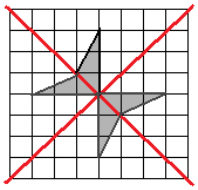

© Cdmasterworks Ltd 2012