MTH 3-17c Assessment 5 Silver Level

Name: _____ Score: ____ / 10 Percentage: %

Class: _____

Outcome 1 - Reduction

Reduce these shapes by the given scale factors...

1.

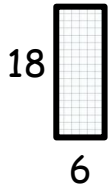

Scale factor = $\frac{1}{6}$

2.

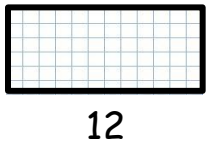

Scale factor = $\frac{1}{3}$

3.

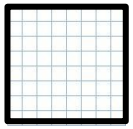

Scale factor = $\frac{1}{4}$

4.

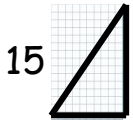

Scale factor = $\frac{1}{5}$

Outcome 2 - Calculating Scale Factor

Calculate the following scale factors of reduction...

5.

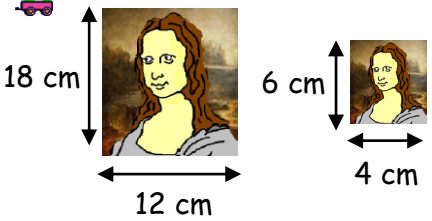

6.

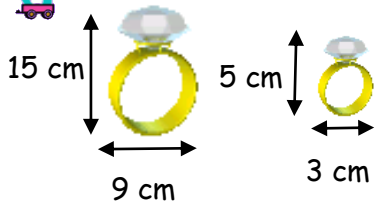

7.

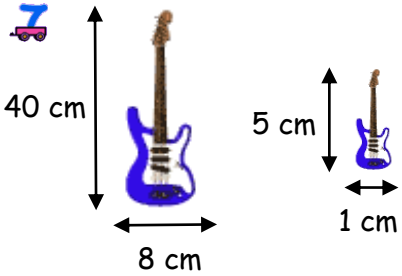

8.

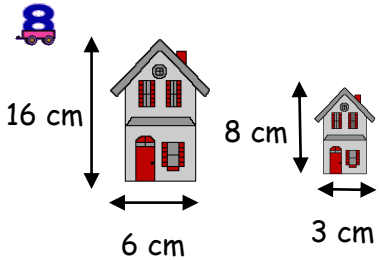

9.

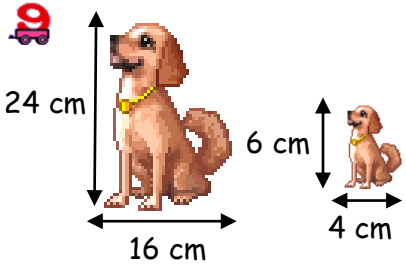

10.

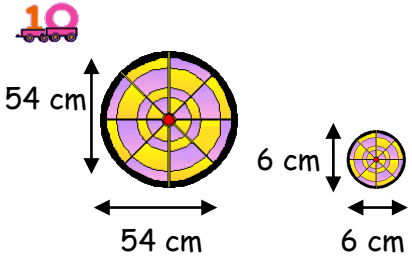

© cdmasterworks 2012